Symmetry

Exercise 1: Lines of Symmetry

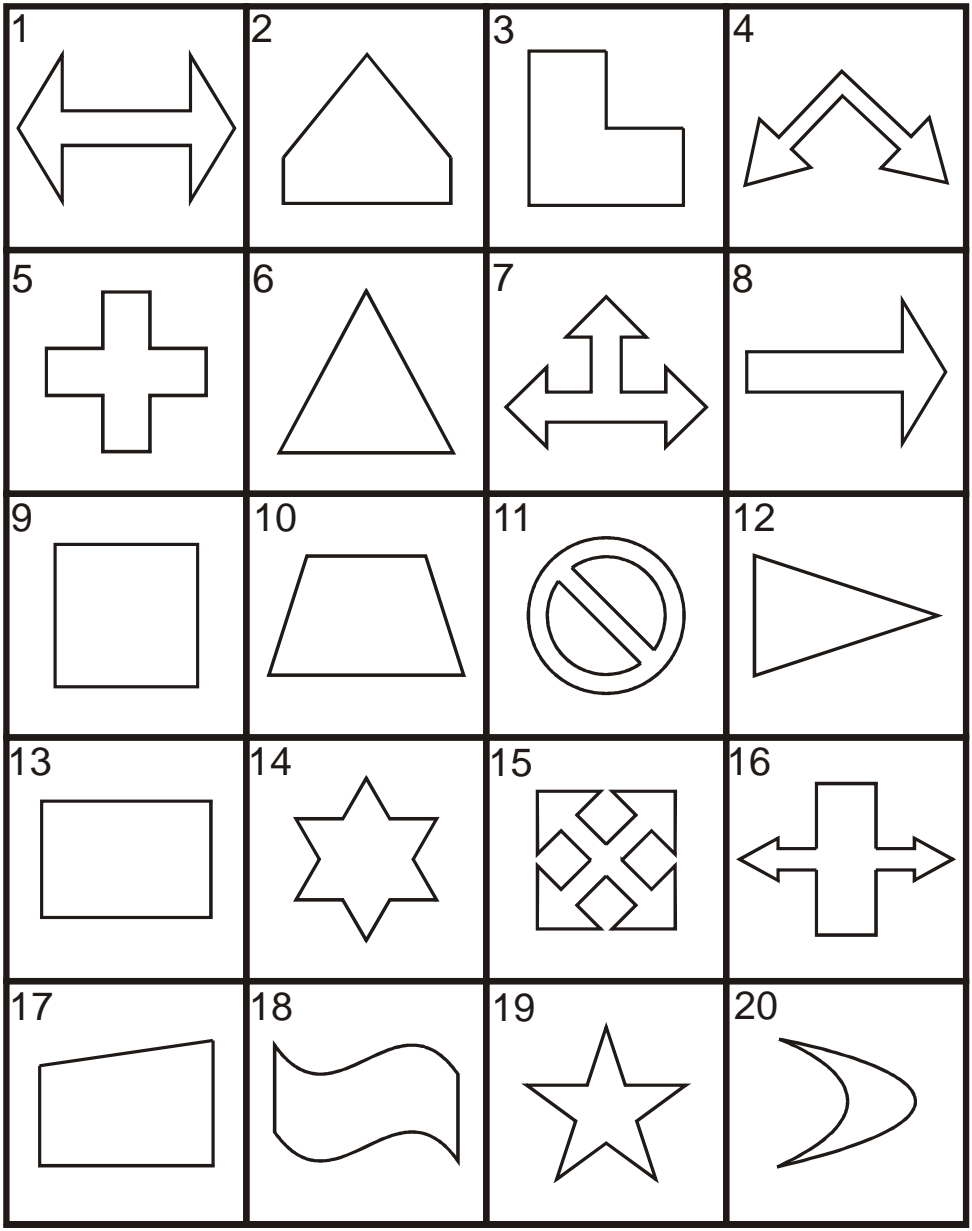